Gr. 4 Reading
Mudd

VIRTUAL SCHOOL DAY #1: Assigned Tuesday, January 17

Reading Assignment: Due: Tuesday, January 24

Standard 4.RL.2.2 Describe a character, setting, or event in a story or play, drawing on specific details in a text, and how that impacts the plot.

Objective: I can identify the setting of a story and explain how the setting impacts the plot.

Instructions:

Log into the website **www.myon.com.**

Click "Log in Now"
School Name: Hoosier Family of Readers
Username: read
Password: read

Click on the black, square, magnifying glass icon to start a search.
Enter Storm of the Century: A Hurricane Katrina Story in the search field and click the round, blue magnifying glass icon. Click on the correct book cover shown in the search results.

Read and/or listen to the book.

Complete the attached graphic organizer based on the setting of the story and how the setting impacts (affects) the actions of the main character, Ricky. The students have used this graphic organizer before, and they are familiar with it.

Return the completed graphic organizer to school on or before Tuesday, January 24.

If you have questions, please contact your child's reading teacher.

catherine.schuler@evsck12.com

jonna.gleason@evsck12.com
cheryl.mudd@evsck12.com
You are welcome to email us at any time, but we will monitor our email specifically for virtual work questions, from 3:30 to 6:00 on Tuesday, January 17 and Thursday, January 19.

Sincerely,
Mrs. Schuler and Mrs. Gleason
Mrs. Mudd

Name _____ Date _____

Setting Web

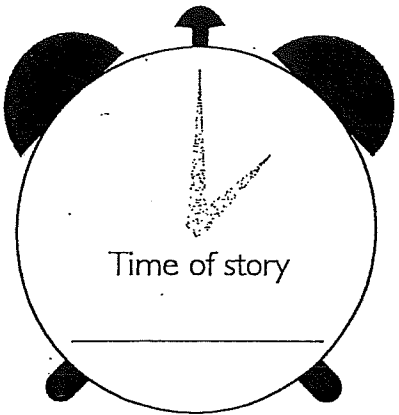

Book title _____

Important characters _____

Setting

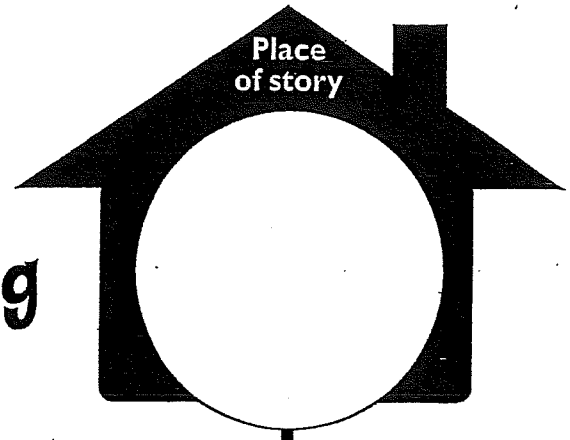

Importance of time to the story
(What happens because the story is set during this time?)

Importance of place to the story
(What happens because the story is set in this place?)

Setting's influence on the main character, _____
(How does this character act or behave because of the time and place in which he or she lives?)

Teaching Reading Through Differentiated Instruction With Leveled Graphic Organizers © Witherell & McMackin, Scholastic Teaching Resources

Gr 4 Math
Mudd

Virtual Snow Day Make-Up Day #1

Grade 4 Math – Decimal Place Value

Assigned Tuesday, January 17, 2017

Due on or before Tuesday, January 24, 2017

Lesson: Decimal Place Value

Indiana Standard: 4.NS6

- Write tenths and hundredths in decimal and fraction notations. Use words, models, standard form and expanded form to represent decimal numbers to hundredths.

Objectives

Explain the values of digits in the decimal places.

Read and write decimals through hundredths.

Explain how decimals and fractions relate.

Lesson:

1. Go to the Youtube website.
2. Search for Math Antics video; Decimal Place Value.
2. Watch the video.
3. Complete the place value exercises.

Questions?

In addition to responding to emails during regular school hours, we will also be available by email on Tuesday and Thursday from 3:30 to 6:00 PM.

Math students may contact us at:
Mrs. Ritter's students: julia.ritter@evsck12.com
Miss Weaver's students: hanah.weaver@evsck12.com
Mrs. Mudd's students: cheryl.mudd@evsck12.com

math Antics
Exercises

Name: _____

Date: _____

Decimal Place Value

1. Fill in the blank.

The symbol that seperates the whole number places from the decimal places is called the _____.

2.

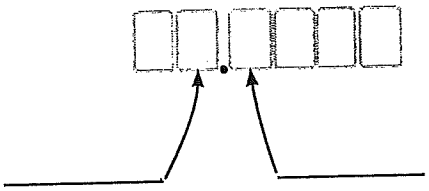

Name the number places:

3.

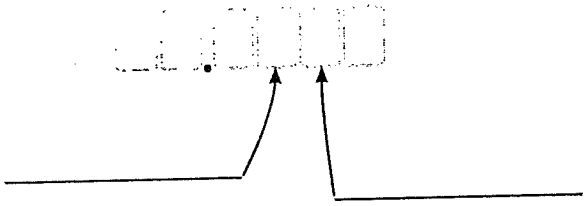

Name the number places:

4. What is the place value of the digit '3' in this number?

1.375

5. What is the place value of the digit '7' in this number?

25.07

6. What is the place value of the digit '8' in this number?

0.2489

7. Write this number in expanded form:

25.36

8. Write this number in expanded form:

7.425

© 2016 Math Plus Motion, LLC

math Antics Worksheets

Name: _____

Date: _____

Identifying Decimal Number Places

NS-DPV 1

Instructions: Use your knowledge of number place names to identify the digits asked for in each problem below.

1. 34.285

What digit is in the tens place? 3

What digit is in the tenths place? 2

2. 1.067

What digit is in the tenths place? ..... ____

What digit is in the hundredths place? ..... ____

3. 410.528

What digit is in the tenths place? ..... ____

What digit is in the thousandths place? ..... ____

4. 3.74195

What digit is in the hundredths place? ..... ____

What digit is in the ten-thousandths place? ..... ____

5. 52.37486

What digit is in the tenths place? ..... ____

What digit is in the hundred-thousandths place? ..... ____

6. 196.7258

What digit is in the hundreds place? ..... ____

What digit is in the hundredths place? ..... ____

7. 7.439185

What digit is in the ones place? ..... ____

What digit is in the millionths place? ..... ____

© 2016 Math Plus Motion, LLC